SPOT THE DIFFERENCE – WORKSHEET NO. 5A

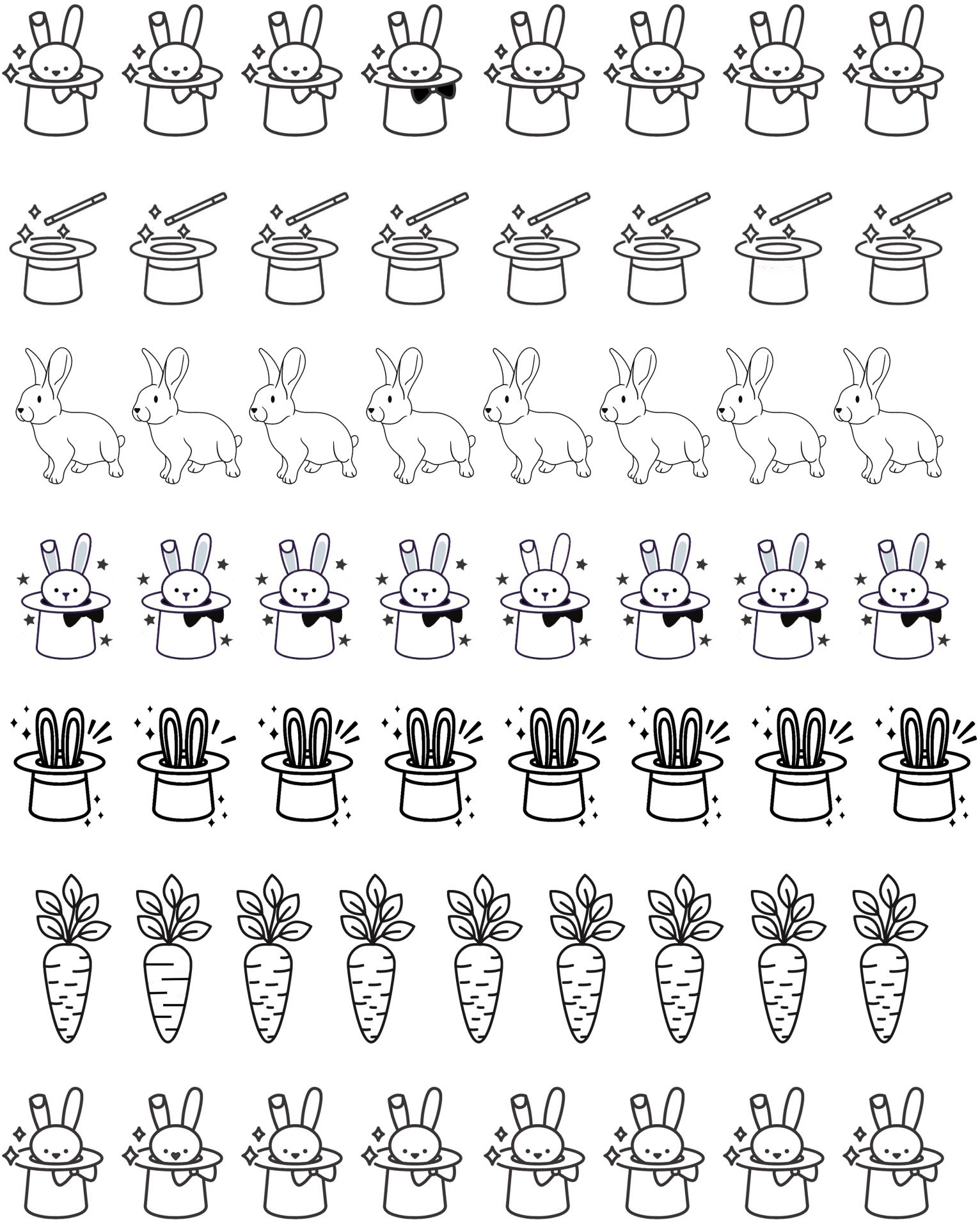

Can you find the odd one out in each row?

SPOT THE DIFFERENCE – WORKSHEET NO. 5B

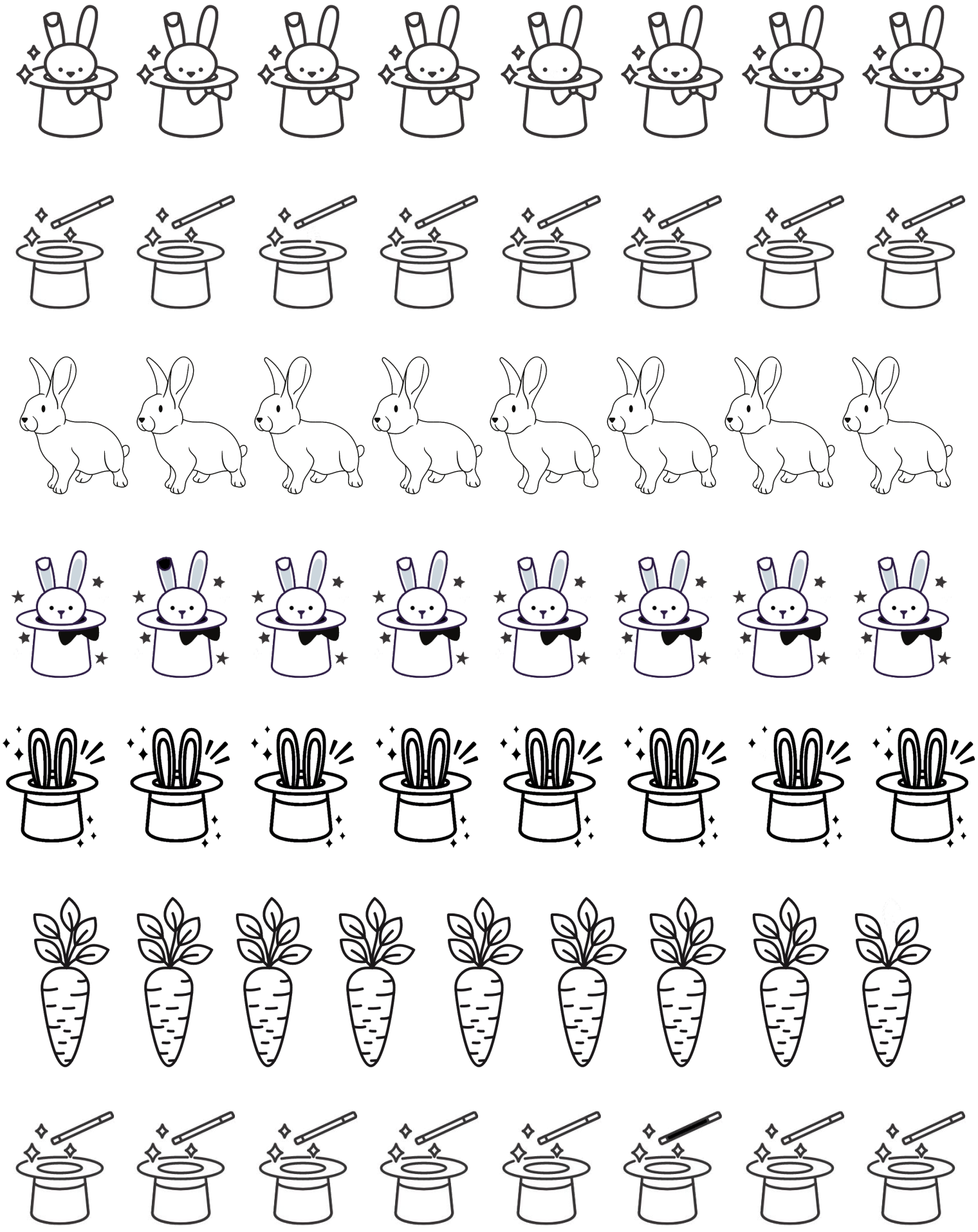

Can you find the odd one out in each row?

SPOT THE DIFFERENCE – WORKSHEET NO. 5C

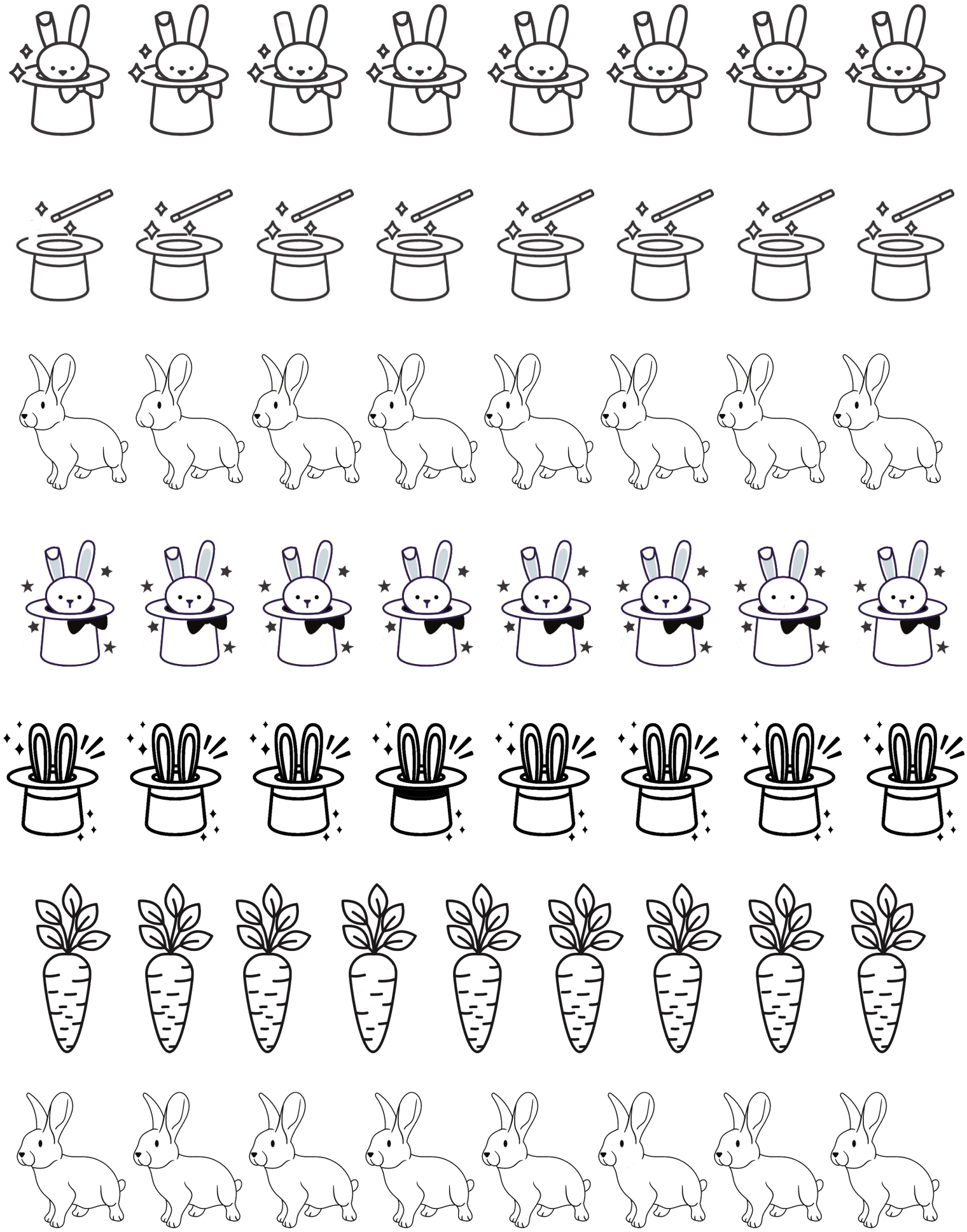

Can you find the odd one out in each row?

SPOT THE DIFFERENCE – WORKSHEET NO. 5D

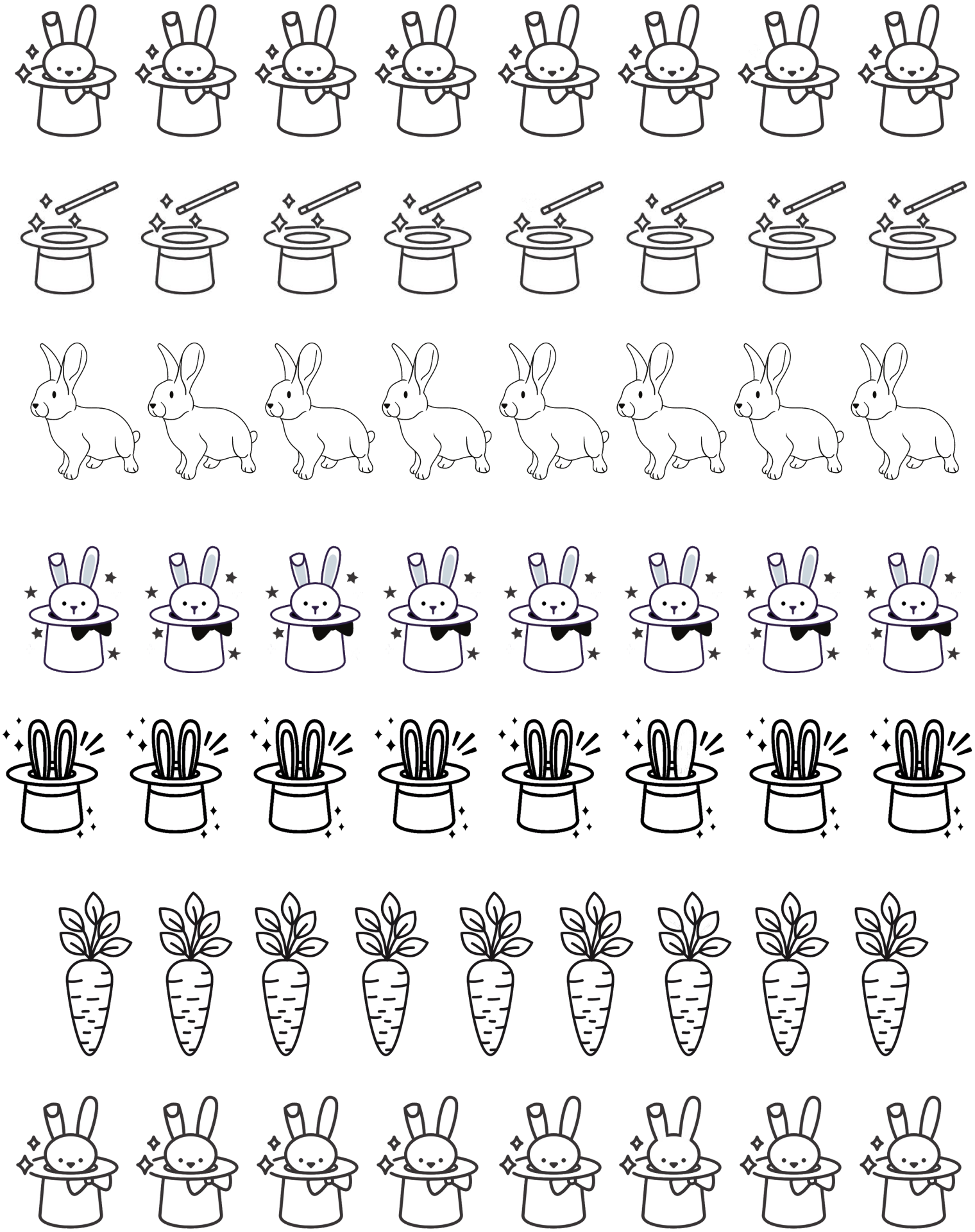

Can you find the odd one out in each row?

SPOT THE DIFFERENCE – WORKSHEET NO. 5E

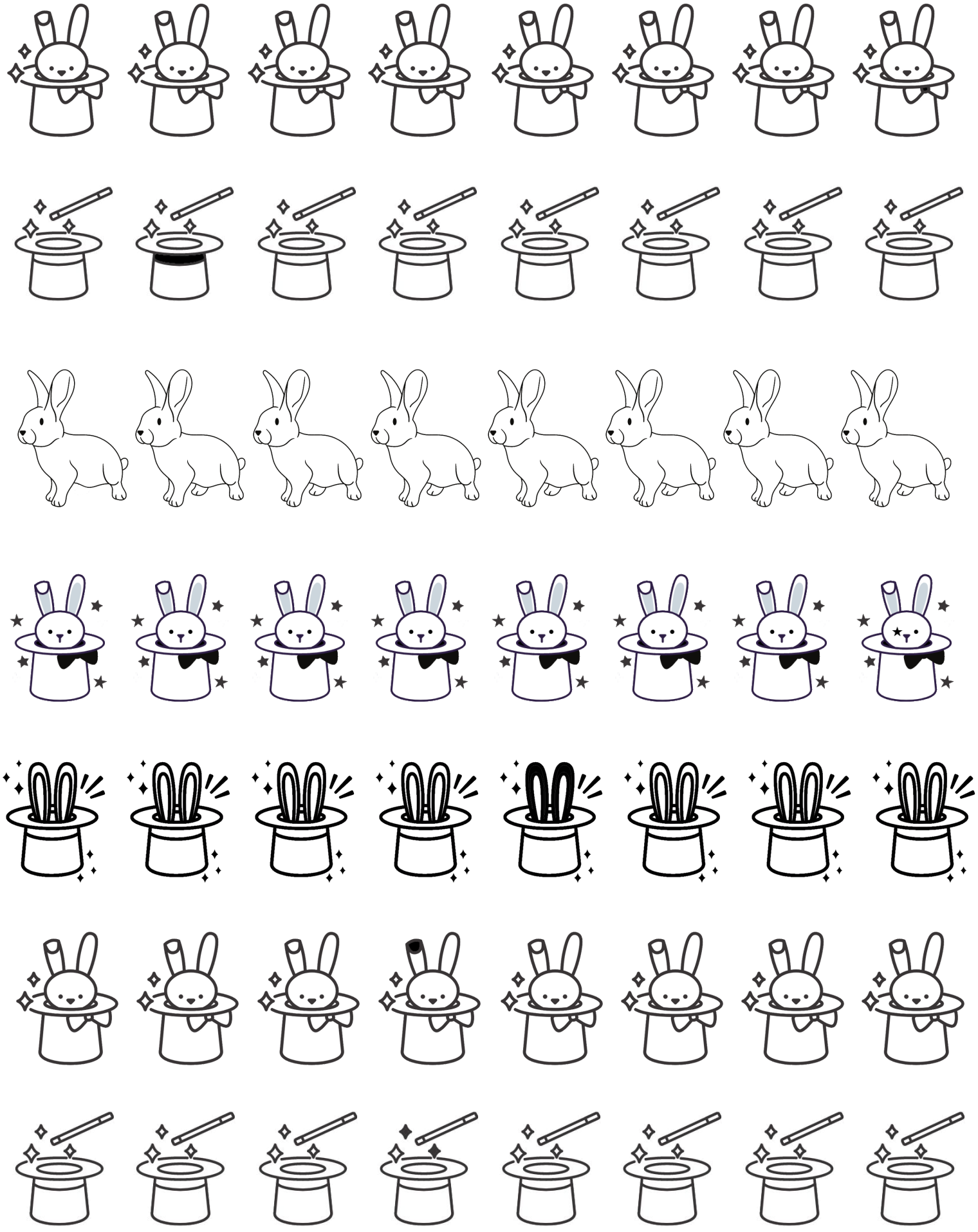

Can you find the odd one out in each row?

SPOT THE DIFFERENCE – WORKSHEET NO. 5F

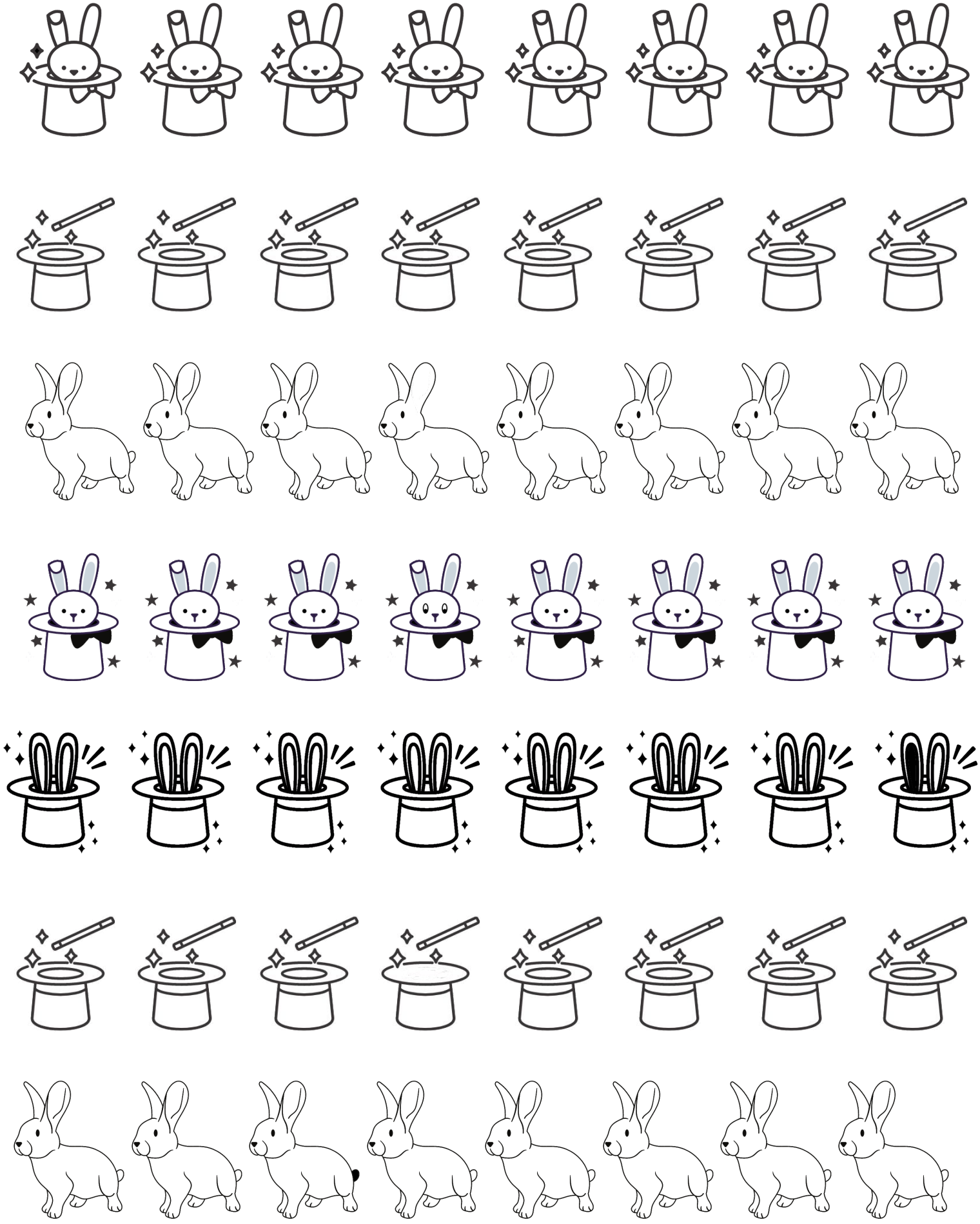

Can you find the odd one out in each row?